3D Shapes Worksheet 3

1)

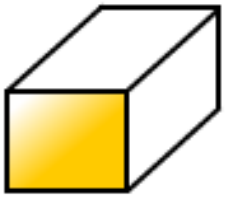

Name _____

Vertices _____

Faces _____

Edges _____

2)

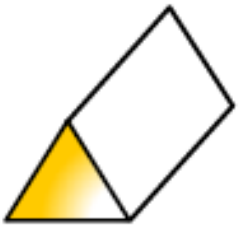

Name _____

Vertices _____

Faces _____

Edges _____

3)

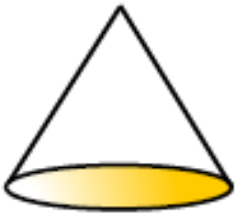

Name _____

Vertices _____

Faces _____

Edges _____

4)

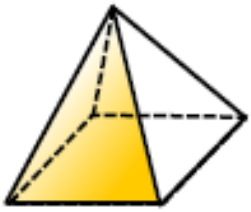

Name _____

Vertices _____

Faces _____

Edges _____

5)

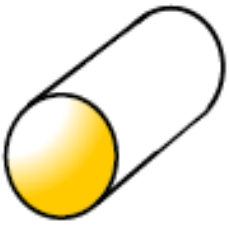

Name _____

Vertices _____

Faces _____

Edges _____

6)

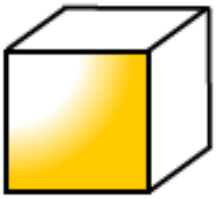

Name _____

Vertices _____

Faces _____

Edges _____

7)

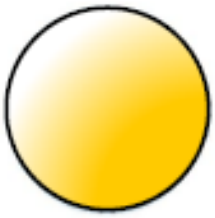

Name _____

Vertices _____

Faces _____

Edges _____

8)

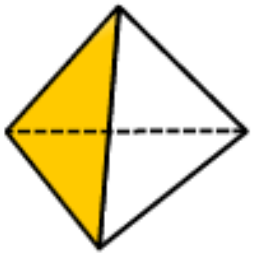

Name _____

Vertices _____

Faces _____

Edges _____

9)

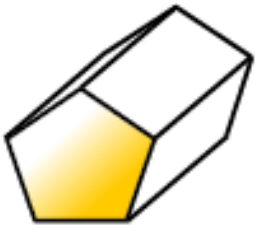

Name _____

Vertices _____

Faces _____

Edges _____

Extension

Shapes A and B are types of prisms and shape C is a type of pyramid. Work out what shapes they are.

A)

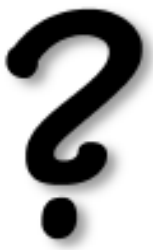

Name _____

Vertices
12

Faces
8

Edges
18

B)

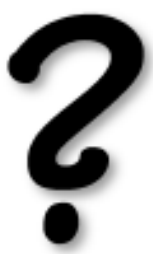

Name _____

Vertices
16

Faces
10

Edges
24

C)

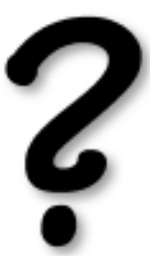

Name _____

Vertices
6

Faces
6

Edges
10

£1.00

WWW.CAZOOMY.COM

Download Including Answers